Z	E

1

Kreise immer 10 ein und trage Zehner und Einer ein.

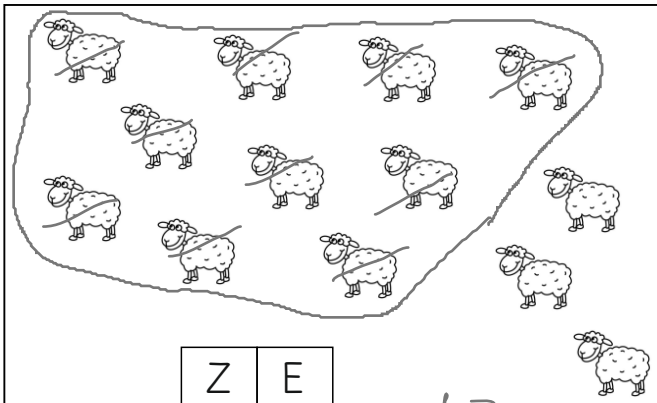

Z	E
1	3

13

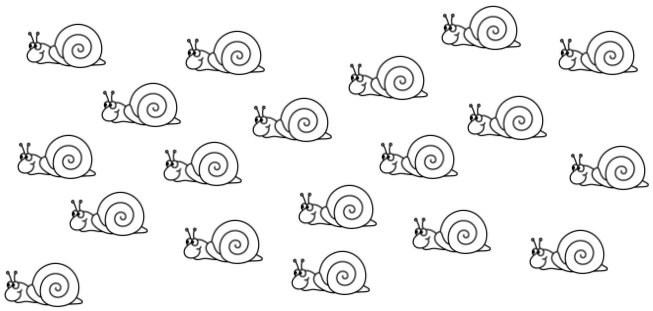

Z	E

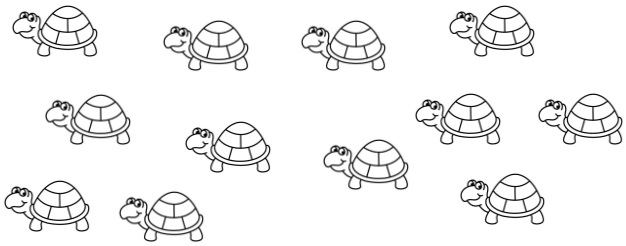

Z	E

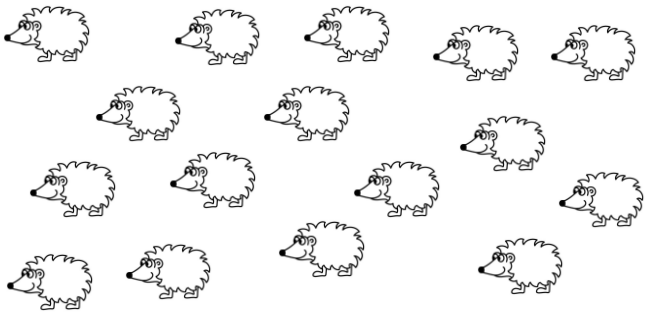

Z	E

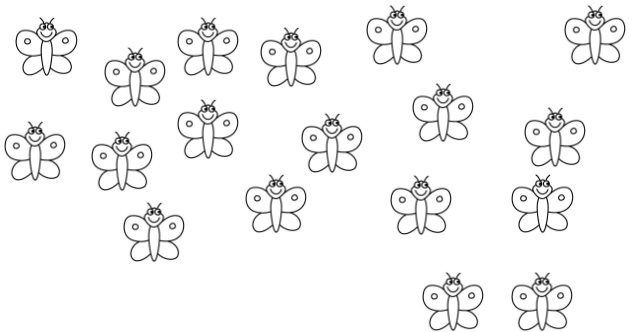

Z	E

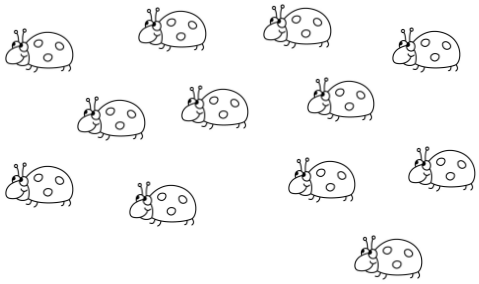

Z	E

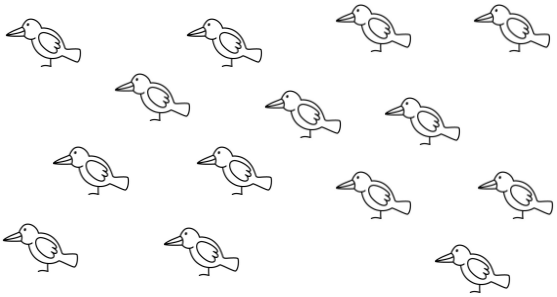

Z	E

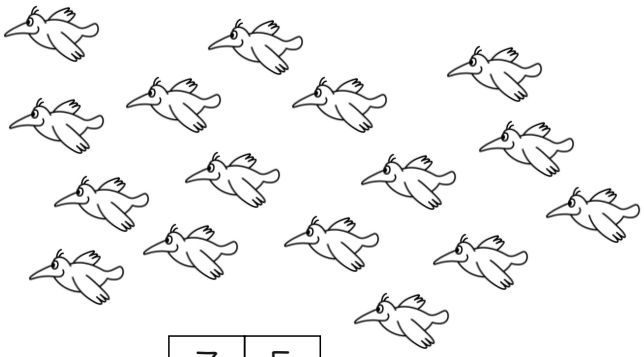

Z	E

Kreise immer 10 ein und trage Zehner und Einer ein.

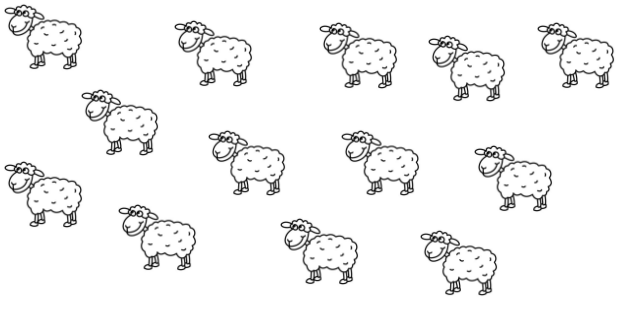

Z	E

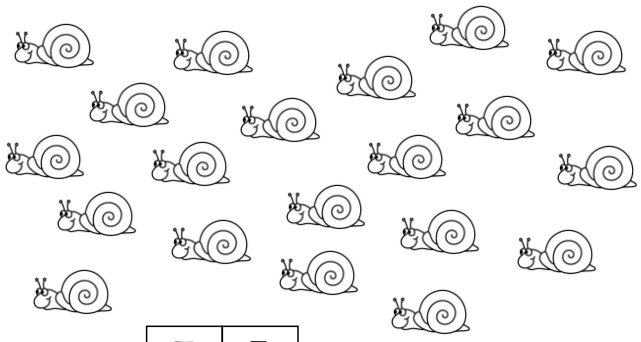

Z	E

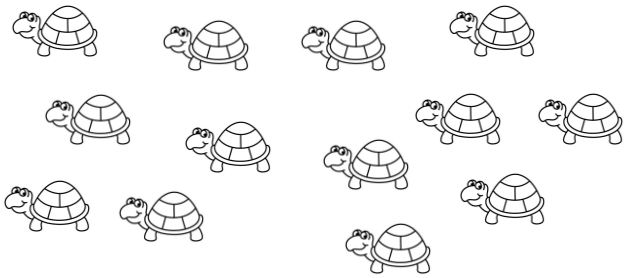

Z	E

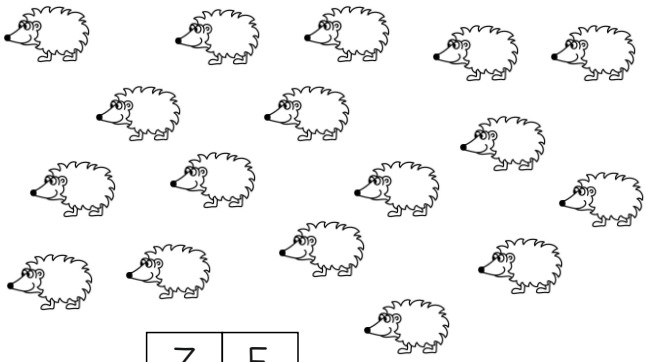

Z	E

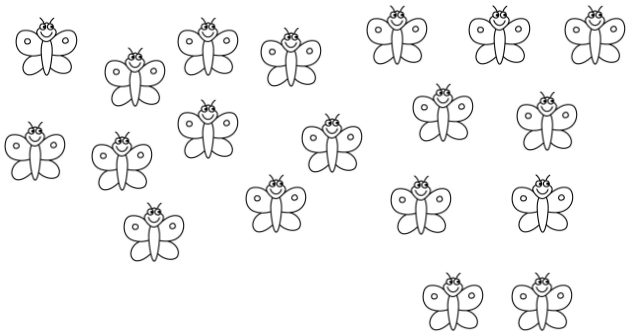

Z	E

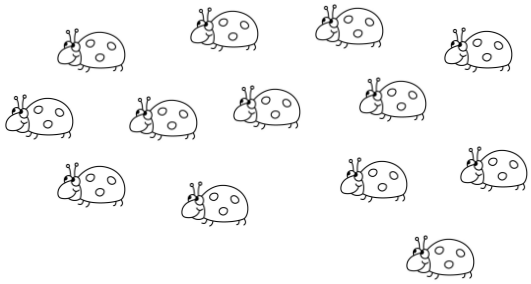

Z	E

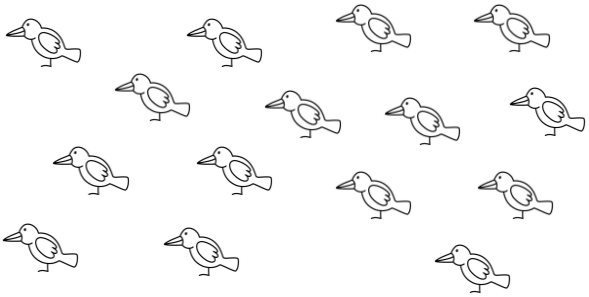

Z	E

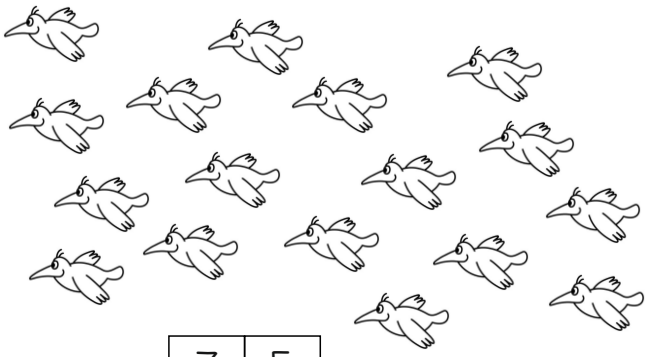

Z	E

Kreise immer 10 ein und trage Zehner und Einer ein.

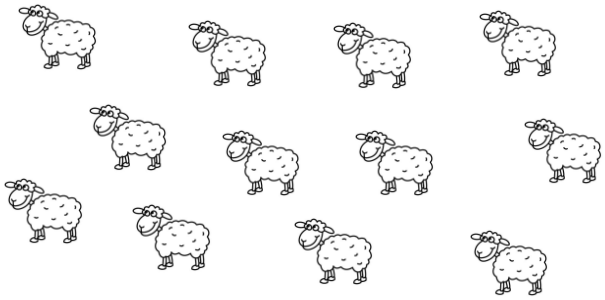

Z	E

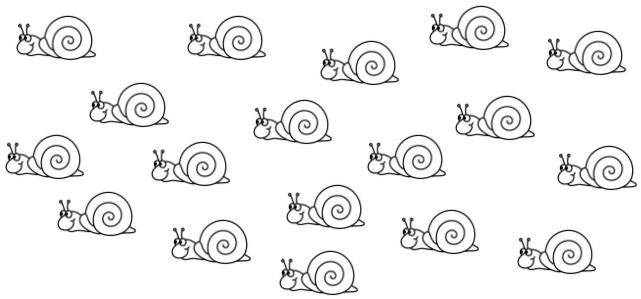

Z	E

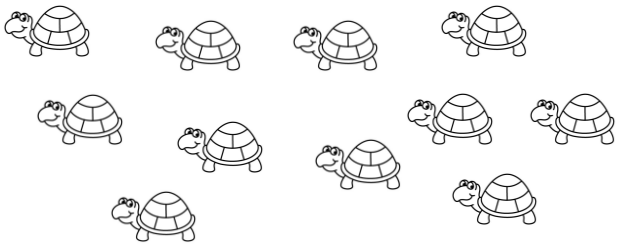

Z	E

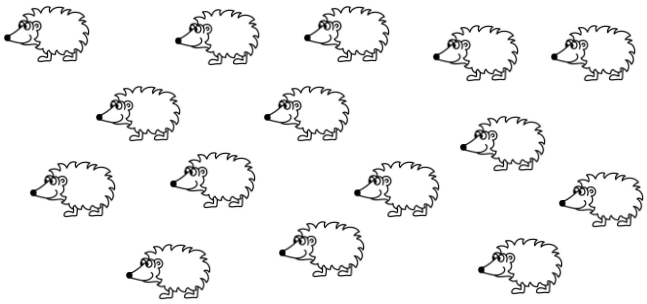

Z	E

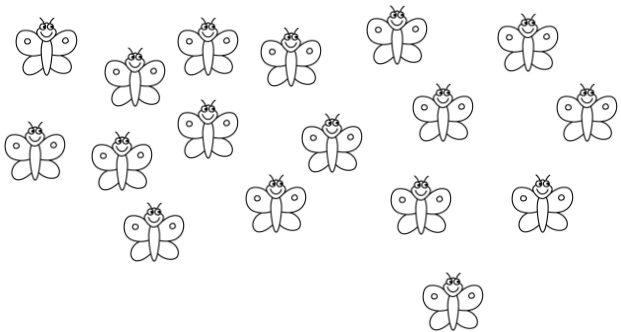

Z	E

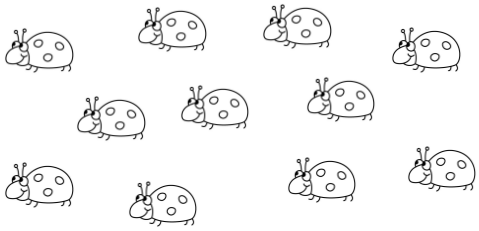

Z	E

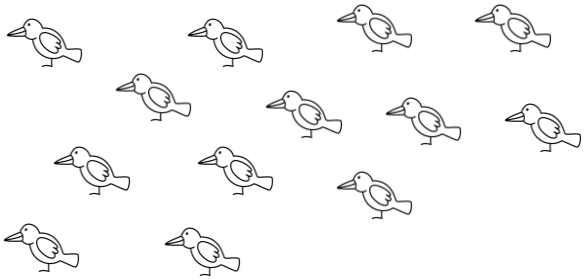

Z	E

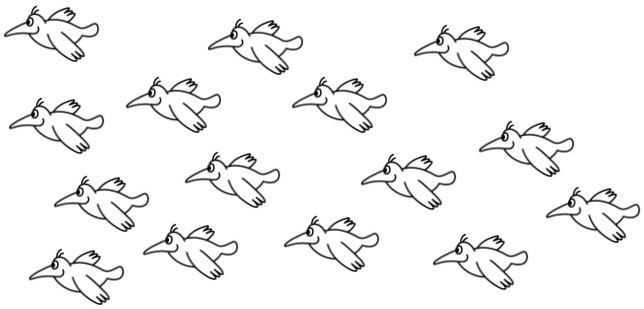

Z	E

Z	E

Kreise immer 10 ein und trage Zehner und Einer ein.

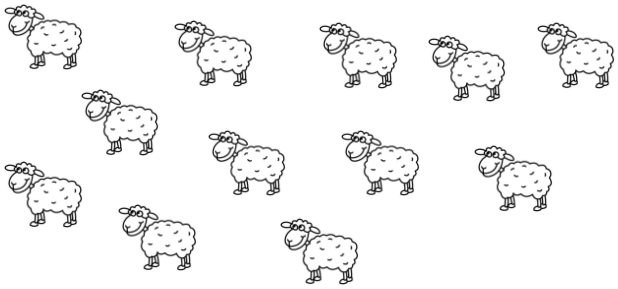

Z	E

_____

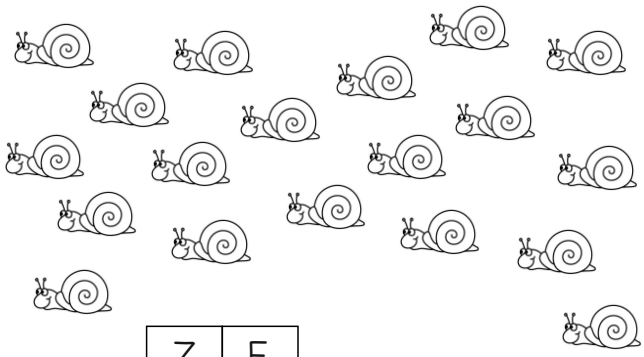

Z	E

_____

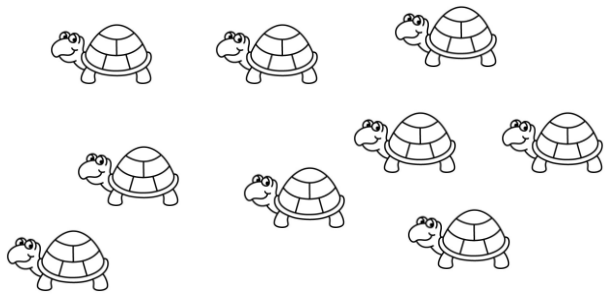

Z	E

_____

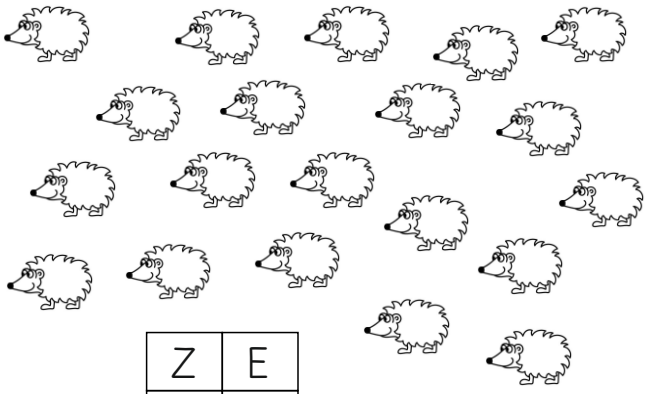

Z	E

_____

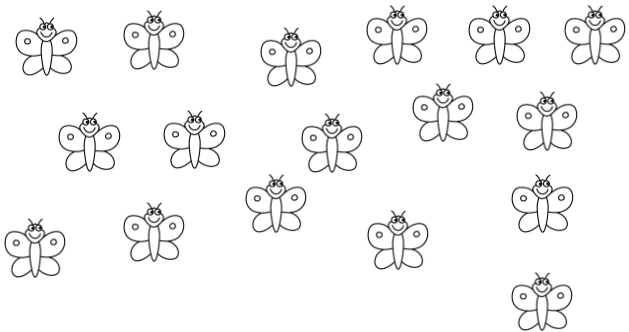

Z	E

_____

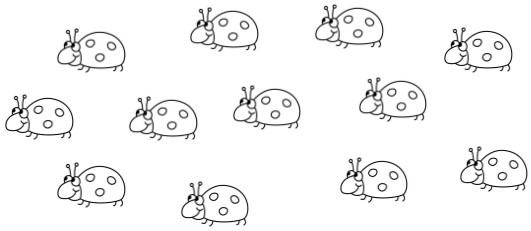

Z	E

_____

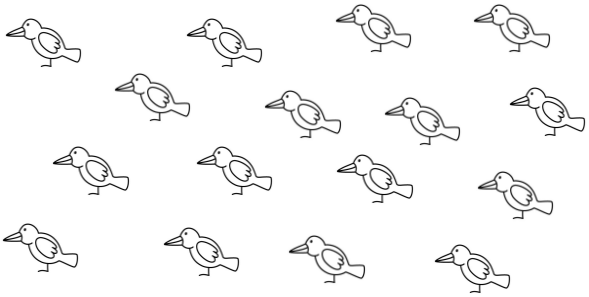

Z	E

_____

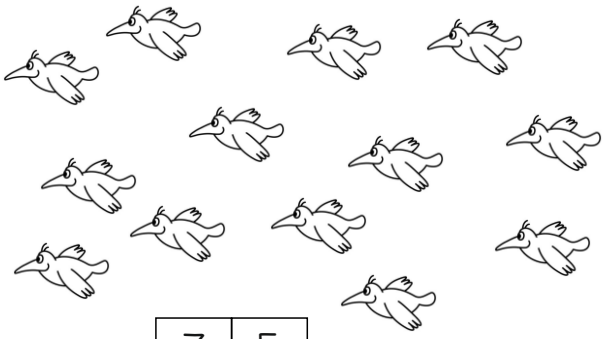

Z	E

_____

Das Zwanzigerfeld

1 Wie viele?

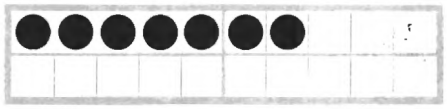

7

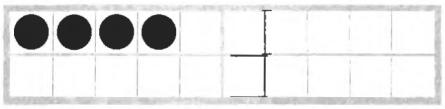

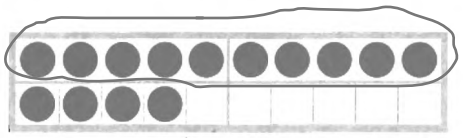

14

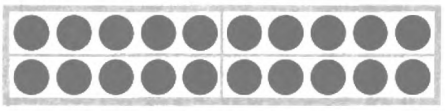

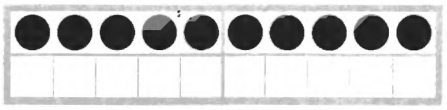

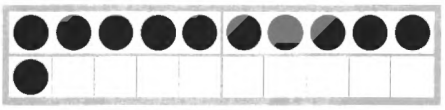

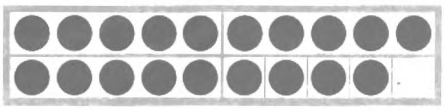

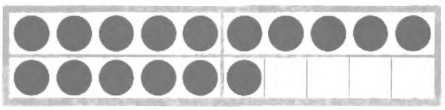

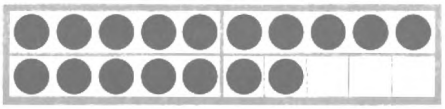

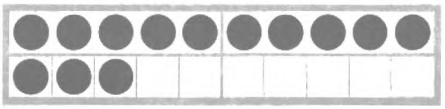

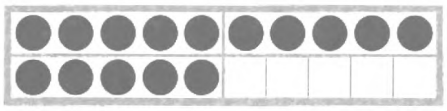

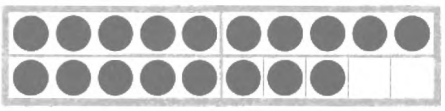

2 Immer 5 mehr.

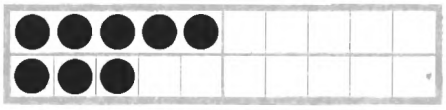

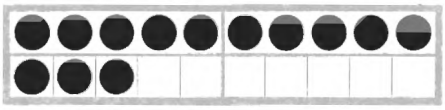

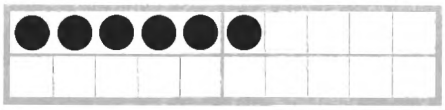

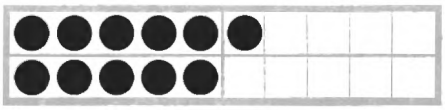

Das Zwanzigerfeld

Kannst Du ganz schnell sagen, wie viele Punkte im Zwanzigerfeld angemalt sind?
Schreibe die Zahlen in die Kästchen.

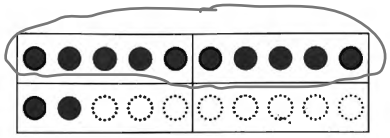

12

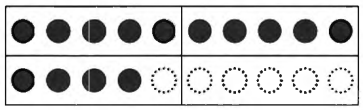

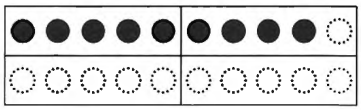

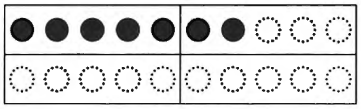

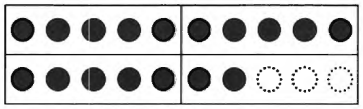

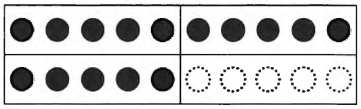

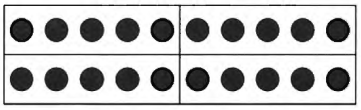

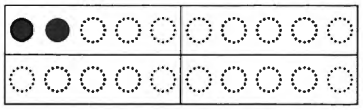

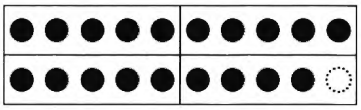

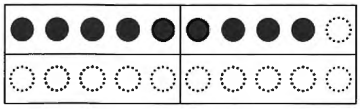

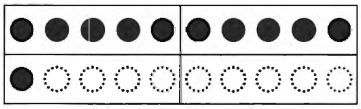

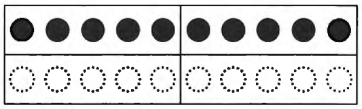

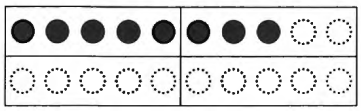

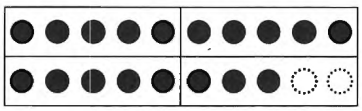

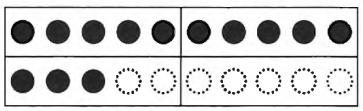

Anzahlen im Zwanzigerfeld bestimmen I

Erkennst du auch hier, ohne zu zählen, wie viele es sind?
Schreibe die Zahlen in die Kästchen.

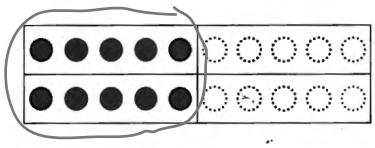

10

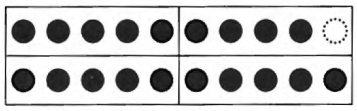

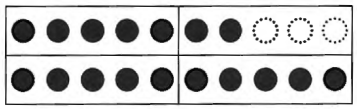

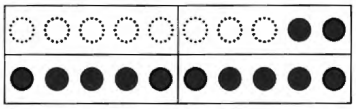

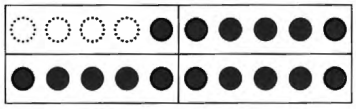

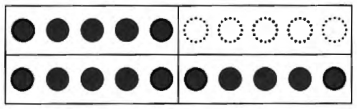

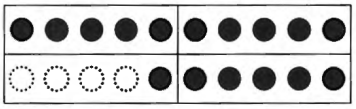

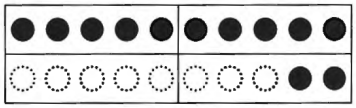

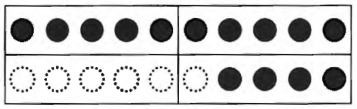

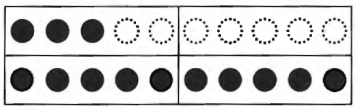

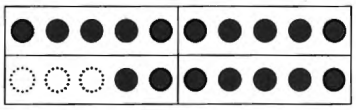

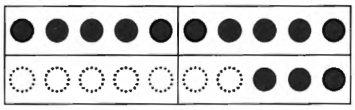

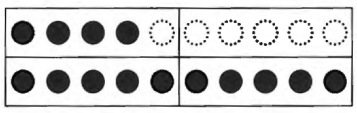

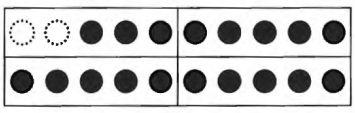

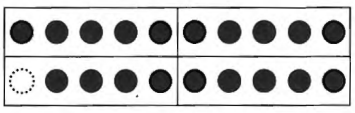